Name: _____

Maths Genie Stage 7

Test D

Instructions

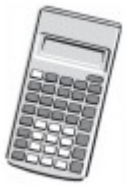

• Use **black** ink or ball-point pen.
• Answer all questions.
• Answer the questions in the spaces provided
– *there may be more space than you need.*
• Diagrams are **NOT** accurately drawn, unless otherwise indicated.
• You must **show all your working out.**
• **Calculators may be used.**

Information

• The marks for each question are shown in brackets
– *use this as a guide as to how much time to spend on each question.*

Advice

• Read each question carefully before you start to answer it.
• Keep an eye on the time.
• Try to answer every question.
• Check your answers if you have time at the end

1 n is an integer such that $-5 < 2n < 4$
Write down all the possible values of n.

…….....…….....

(Total for Question 1 is 2 marks)

---

2 The probability that a sunflower seed will germinate is 0.84

Alan is going to plant 50 sunflower seeds.

Work out an estimate for the number of seeds that will germinate.

.....

(Total for Question 2 is 2 marks)

3

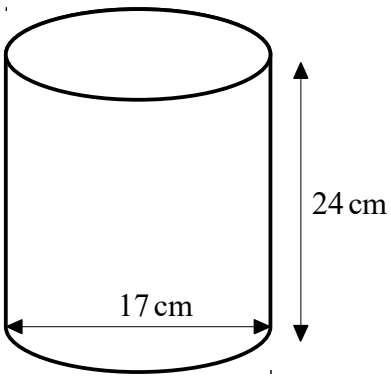

A solid cylinder has a diameter of 17 cm and a height of 24 cm.

Work out the total surface area of the cylinder.
Give your answer correct to 3 significant figures.

.....cm^2

(Total for Question 3 is 3 marks)

4 Perrie invests £9200 for 3 years in a savings account.
She gets 2.4% per annum compound interest.

Calculate **the total amount of interest** Perrie will get after 3 years.

£….....

(Total for Question 4 is 3 marks)

5

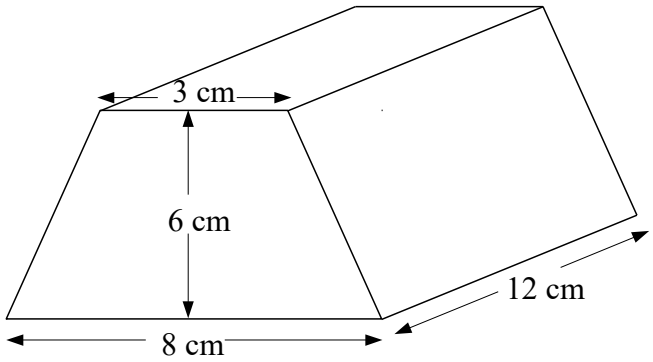

The diagram shows a prism.
The cross-section of the prism is a trapezium.

Work out the volume of the prism.

….....…….....cm^3

(Total for Question 5 is 3 marks)

6

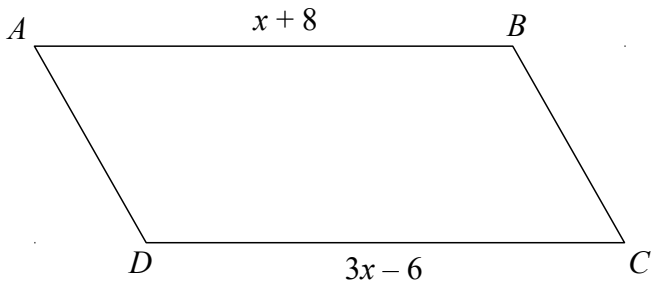

ABCD is a parallelogram
All measurements are in centimetres.
The perpendicular height of the parallelogram is 5 cm.

Find the area of *ABCD*

.....

(Total for Question 6 is 4 marks)

7

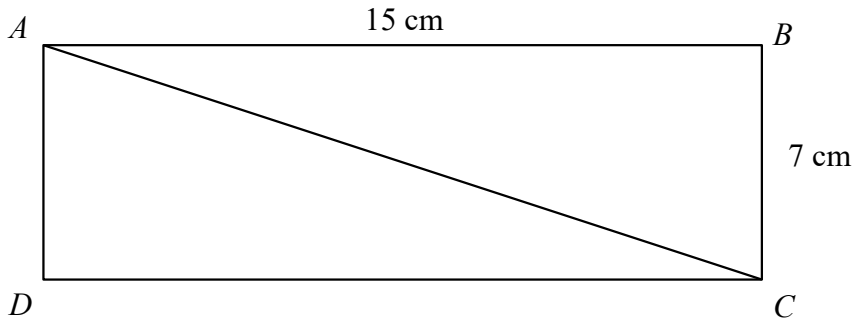

ABCD is a rectangle .
Calculate the length of the diagonal *AC*.

Give your answer correct to 1 decimal place.

….....cm

(Total for Question 7 is 3 marks)

---

8 Here are the first four terms of an arithmetic sequence.

33 29 25 21

Write down an expression, in terms of *n*, for the *n*th term of the sequence.

.....….....

(Total for Question 8 is 2 marks)

9

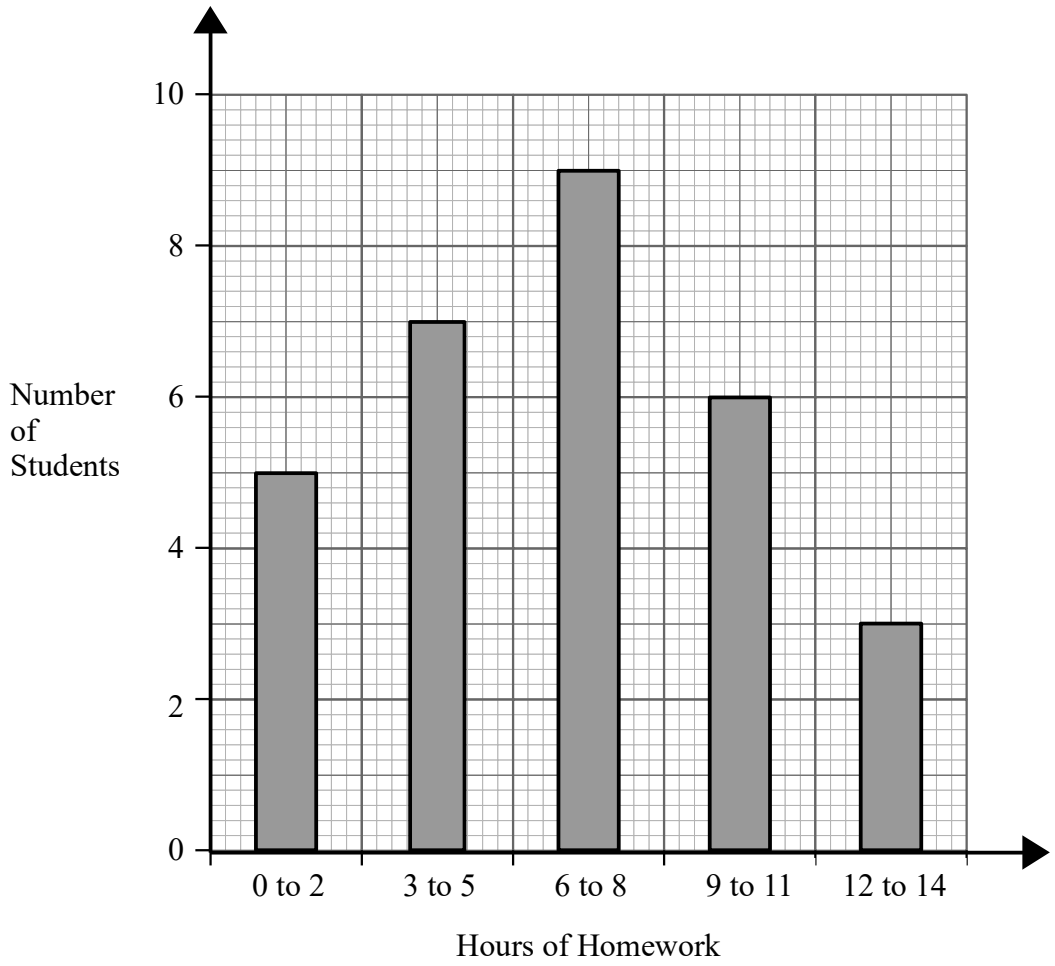

The bar chart shows how many hours of homework 30 students did last week.

Calculate an estimate for the mean number of hours of homework.

..... hours

(Total for Question 9 is 3 marks)