Name: _____

Maths Genie Stage 3

Test B

Instructions

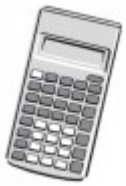

• Use **black** ink or ball-point pen.
• Answer all questions.
• Answer the questions in the spaces provided
– *there may be more space than you need.*
• Diagrams are **NOT** accurately drawn, unless otherwise indicated.
• You must **show all your working out.**
• **Calculators may be used.**

Information

• The marks for each question are shown in brackets
– *use this as a guide as to how much time to spend on each question.*

Advice

• Read each question carefully before you start to answer it.
• Keep an eye on the time.
• Try to answer every question.
• Check your answers if you have time at the end

1 Write 23% as a fraction.

.....

(Total for Question 1 is 1 mark)

---

2 Write 0.79 as a percentage.

..... %

(Total for Question 2 is 1 mark)

---

3 Solve $7g = 42$

$g =$ .....

(Total for Question 3 is 1 mark)

---

4 Ava wants to buy as many chocolate bars as she can.

She has £5 to spend on chocolate bars.

Each chocolate bar costs £0.42

Work out how much change Ava will get from £5.

£.....

(Total for Question 4 is 3 marks)

5 Use your calculator to work out $\dfrac{\sqrt{15.6 - 4.32}}{3.78^2}$

(a) Write down all the figures on your calculator display.

.....

(2)

(b) Write your answer to part (a) correct to 2 decimal places.

.....

(1)

(Total for Question 5 is 3 marks)

---

6 $v = u + at$

$u = 3$
$a = 10$
$t = 6$

Work out the value of v.

$v =$ .....

(Total for Question 6 is 2 marks)

7

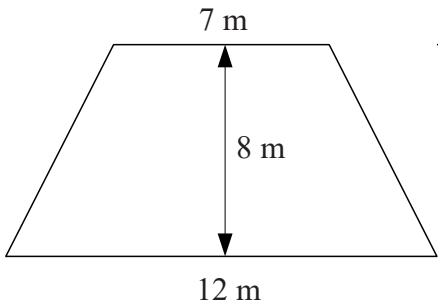

The diagram shows a garden is in the shape of a trapezium.

Find the area of the garden.

.....

(Total for Question 7 is 3 marks)

8 Solve $25 - m = 11$

$m =$ .....

(Total for Question 8 is 1 mark)

9 Here are the weights, in grams, of 6 potatoes

137 123 107 125 151 146

(a) Work out the range.

….....

(1)

(b) Work out the median weight.

….....… g

(2)

(Total for Question 9 is 3 marks)

10 Here are the times, in seconds, it took 20 people to run a race.

62	79	69	61	86	73	82	52	59	82
64	74	55	71	63	80	76	66	53	63

Draw an ordered stem and leaf diagram to show this information.

Key:

(Total for Question 10 is 3 marks)

11

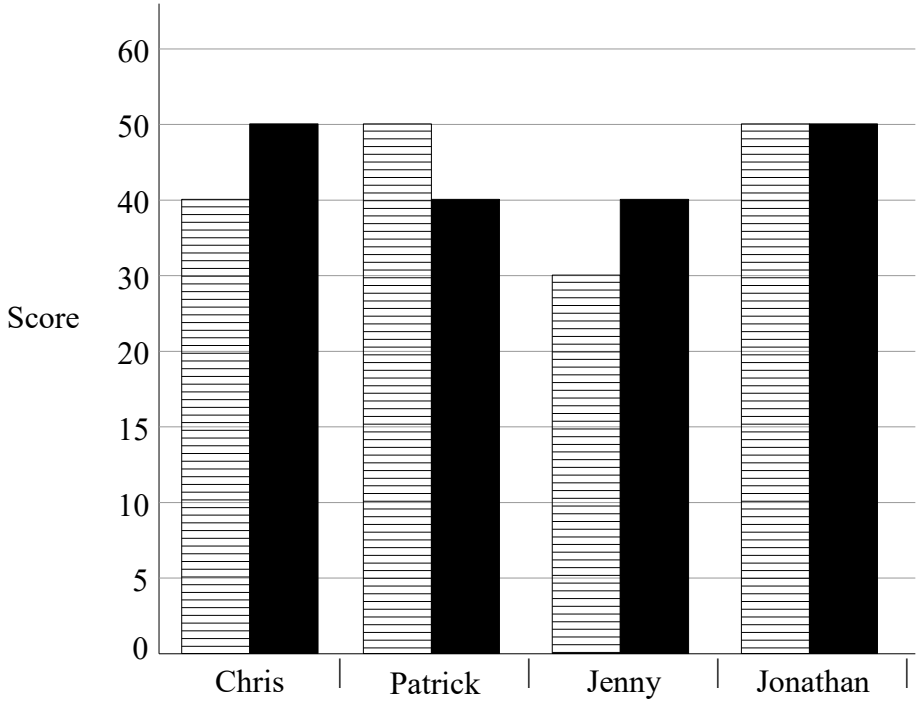

Here is a bar chart showing the scores of five students in their Maths and Science tests.

Write down two things wrong with this graph.

1 .....

2 .....

(Total for Question 11 is 2 marks)

12

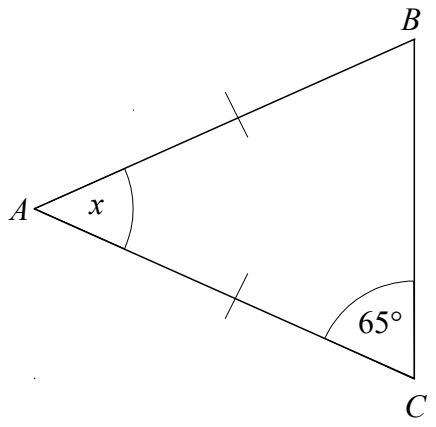

ABC is an isosceles triangle Work out the size of the angle marked *x*.

.....°

(Total for Question 12 is 2 marks)