Name: _____

GCSE (1 – 9)

Circle Theorems

Instructions

• Use **black** ink or ball-point pen.
• Answer all questions.
• Answer the questions in the spaces provided
– *there may be more space than you need.*
• Diagrams are **NOT** accurately drawn, unless otherwise indicated.
• You must **show all your working out.**

Information

• The marks for each question are shown in brackets
– *use this as a guide as to how much time to spend on each question.*

Advice

• Read each question carefully before you start to answer it.
• Keep an eye on the time.
• Try to answer every question.
• Check your answers if you have time at the end

1

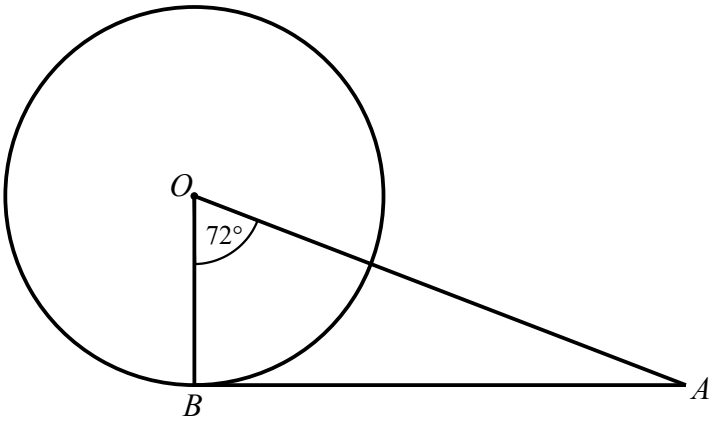

B is a point on the circumference of a circle, centre *O*.
AB is a tangent to the circle.

Angle *BOA* = 72°

Work out the size of angle *BAO*.
You must show all your working.

°

.....

(Total for Question 1 is 2 marks)

2

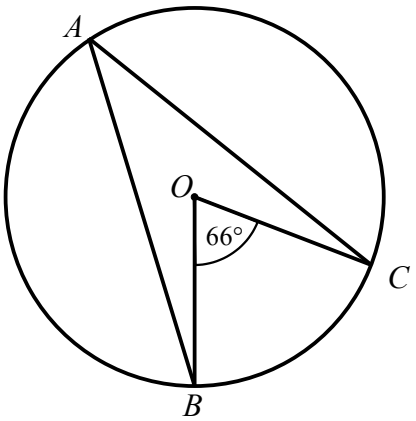

A, B, C and *D* are points on the circumference of a circle.

Angle *BOC* = 66°

(i) Find the size of angle *BAC*.

°

(ii) Give a reason for your answer. .....

.....

.....

(Total for Question 2 is 2 marks)

3

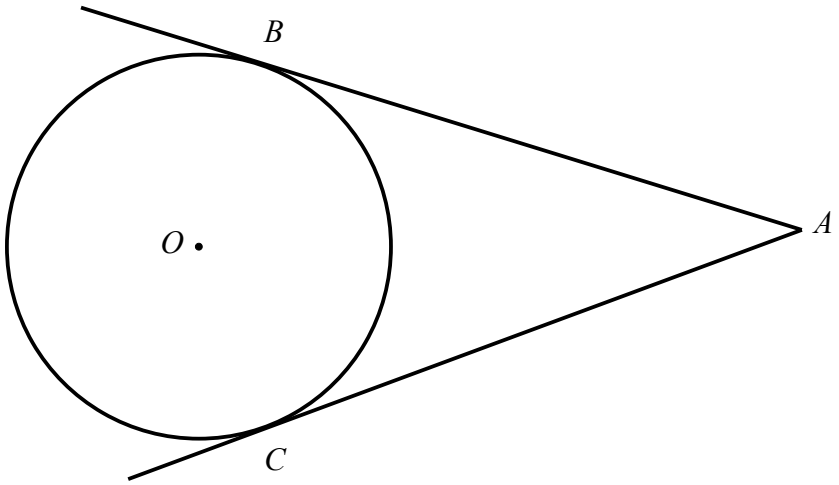

B and *C* are points on a circle, centre *O*.
AB and *AC* are tangents to the circle.

Angle *BAC* = 40°

Work out the size of angle *BOC*.
You must show all your working.

°

.....

(Total for Question 3 is 3 marks)

4

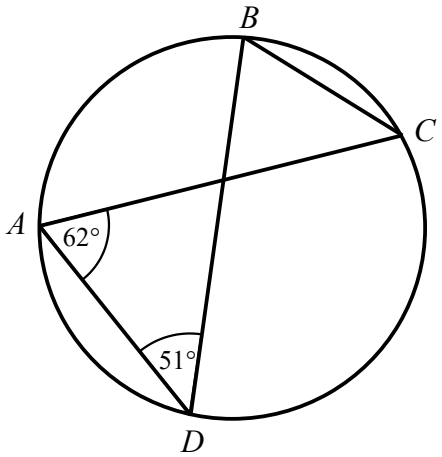

A, B, C and *D* are points on the circumference of a circle.

Angle *CAD* = 62°
Angle *ADB* = 51°

(i) Find the size of angle *ACB*.

°

.....

(ii) Give a reason for your answer.

.....

.....

(Total for Question 4 is 2 marks)

5

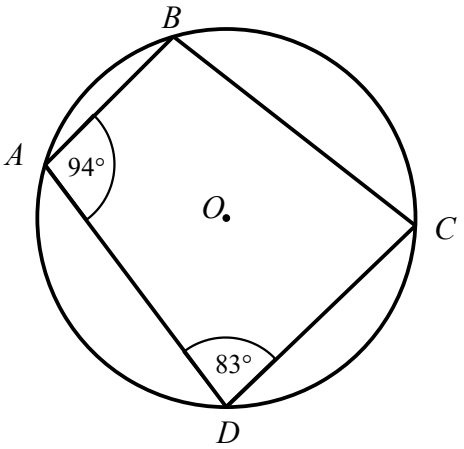

A, B, C and *D* are points on the circumference of a circle.

Angle *BAD* = 94°
Angle *ADC* = 83°

(i) Find the size of angle *ABC.*

.....°

(ii) Give a reason for your answer.

.....

.....

(Total for Question 5 is 2 marks)

6

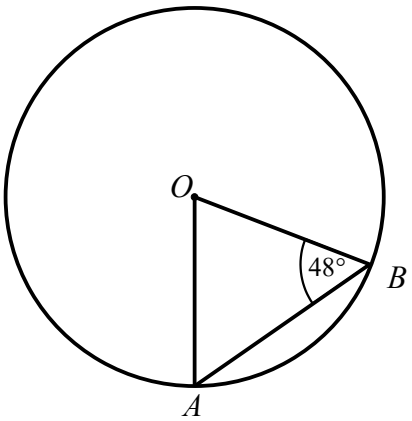

A and *B* are points on the circumference of a circle, centre *O*.

Angle *ABO* = 48°

(i) Find the size of angle *AOB.*

.....°

(ii) Give a reason for your answer.

.....

.....

(Total for Question 6 is 2 marks)

7

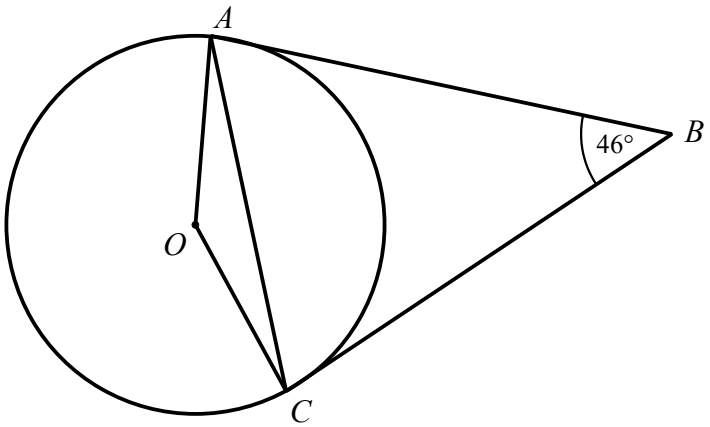

A and C are points on the circumference of a circle, centre O.
AB and BC are tangents to the circle.

Angle $ABC = 46°$

Find the size of angle OAC.
Give reasons for each stage of your working.

°

(Total for Question 7 is 4 marks)

8

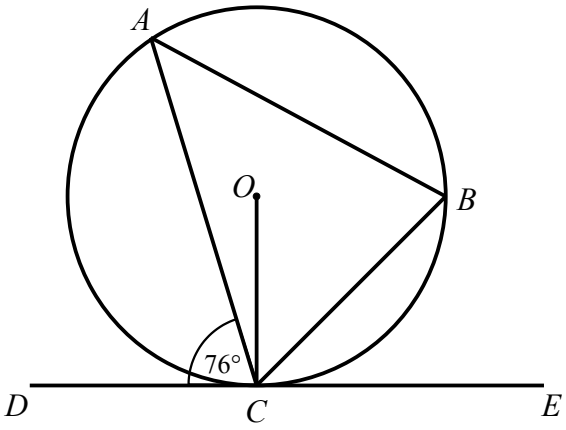

A and *B* are points on the circumference of a circle, centre *O*.
DCE is a tangent to the circle.

Angle *ACD* = 76°

(a) Find the size of angle *ACO*.
Give reasons for each stage of your working.

°

(2)

(b) Find the size of angle *ABC*.
Give reasons for each stage of your working.

°

(2)

(Total for Question 8 is 4 marks)

9

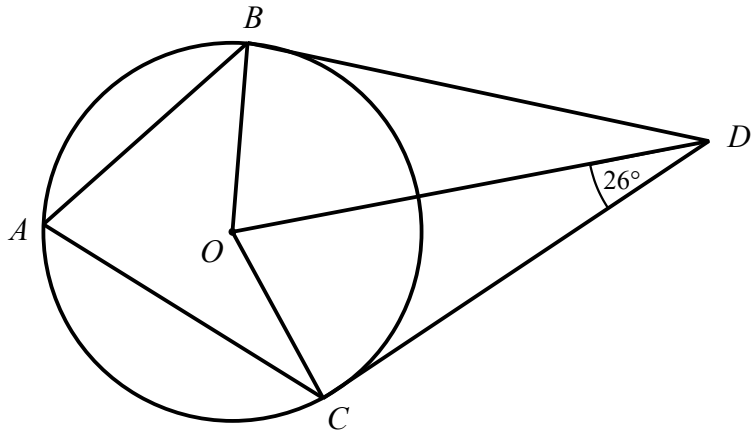

A, B and *C* are points on the circumference of a circle, centre *O*.
BD and *CD* are tangents to the circle.

Angle *ODC* = 26°

Find the size of angle *BAC*.
Give reasons for each stage of your working.

.....°

(Total for Question 9 is 4 marks)

10

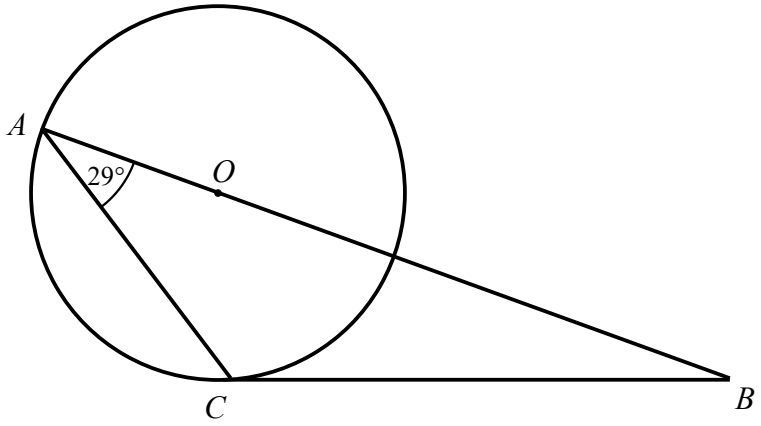

A and *C* are points on the circumference of a circle, centre *O*.
BC is a tangent to the circle.

Angle *CAB* = 29°

Find the size of angle *ABC*.
You must show all your working.

°

.....

(Total for Question 10 is 4 marks)

11

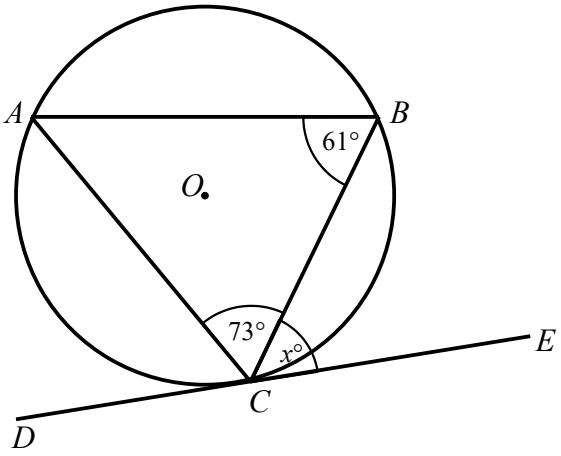

A, B and *C* are points on the circumference of a circle, centre *O*.
DCE is a tangent to the circle.

Angle *ABC* = 61°
Angle *ACB* = 73°
Angle *BCE* = *x*°

Find the value of *x*.
Give reasons for each stage of your working.

°

.....

(Total for Question 11 is 3 marks)

12

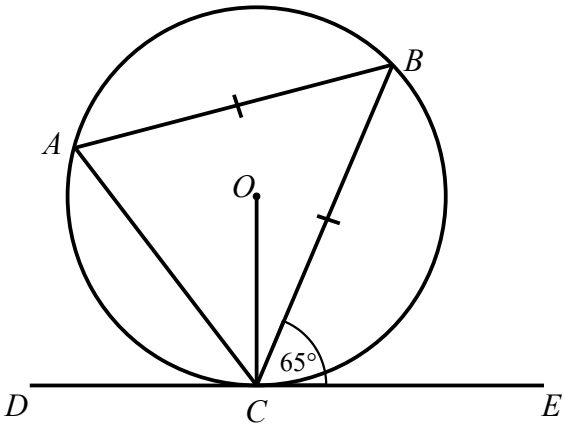

A, B and *C* are points on the circumference of a circle, centre *O*.
DCE is a tangent to the circle.

AB = *BC*
Angle *BCE* = 65°

Find the size of angle *AOC*.
You must show all your working.

°

(Total for Question 12 is 4 marks)

13

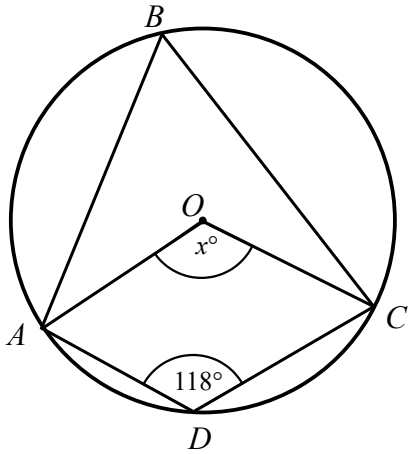

A, B, C and *D* are points on the circumference of a circle, centre *O*.

Angle *ADC* = 118°
Angle *AOC* = *x*°

Work out the value of *x*.
You must show all your working.

°

(Total for Question 13 is 3 marks)

14

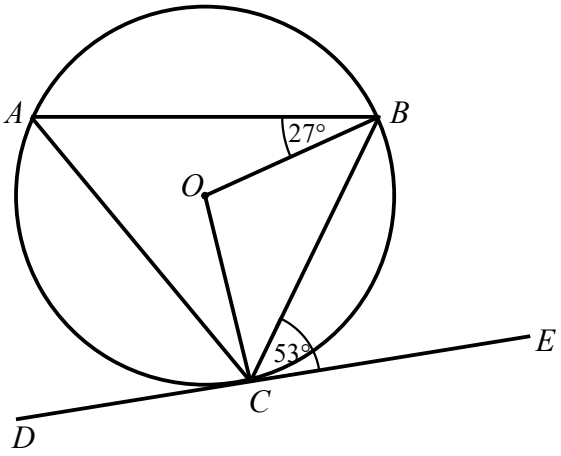

A, B and *C* are points on the circumference of a circle, centre *O*.
DCE is a tangent to the circle.

Angle *ABO* = 27°
Angle *BCE* = 53°

Find the size of angle *ACO*.
Give reasons for each stage of your working.

°

.....

(Total for Question 14 is 4 marks)

15

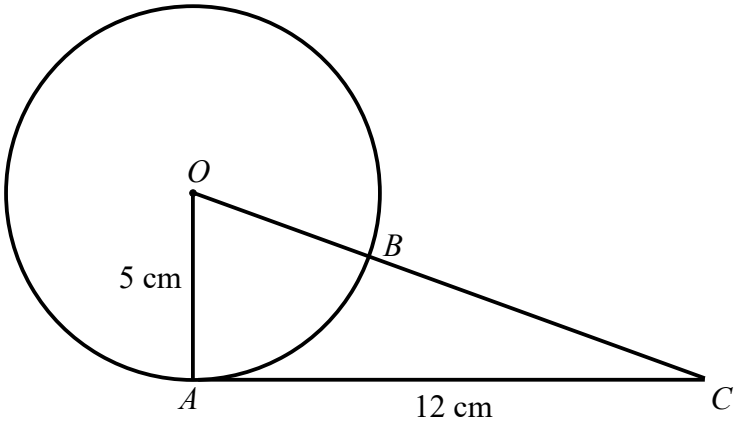

A and *B* are points on the circumference of a circle, centre *O*.
AC is a tangent to the circle.
OBC is a straight line.

OA = 5 cm
AC = 12 cm

Find the length of *BC*.
You must show all your working.

..... cm

(Total for Question 15 is 4 marks)

16

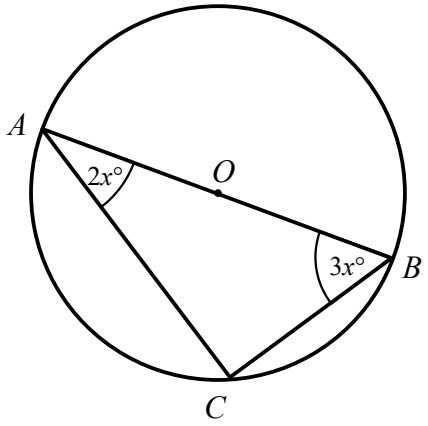

A, B and *C* are points on the circumference of a circle, centre *O*.

Angle $CAB = 2x°$
Angle $ABC = 3x°$

Find the value of x.
You must show all your working.

$x =$ .....

(Total for Question 16 is 3 marks)

17

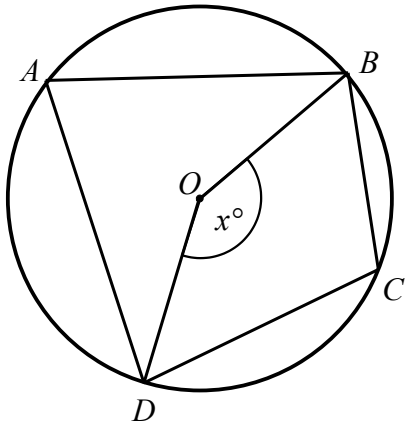

A, B, C and *D* are points on the circumference of a circle, centre *O*.

Angle $BOD = x°$

Find the size of angle *BCD*, in terms of *x*.
Give reasons for each stage of your working.

(Total for Question 17 is 3 marks)

18

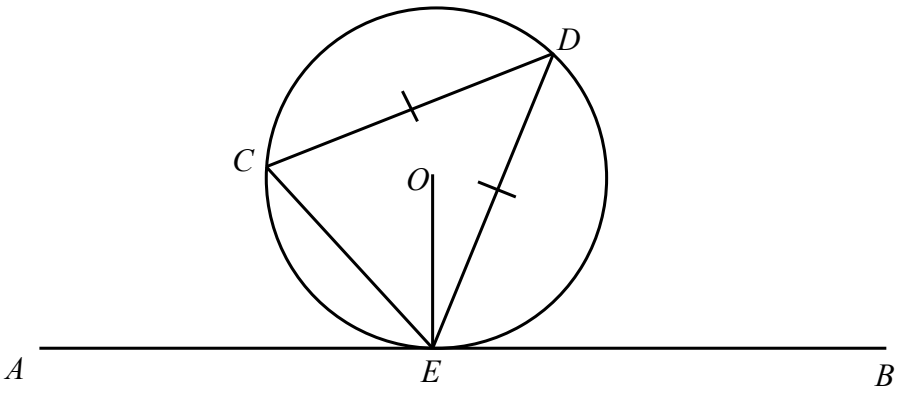

C, D and E are points on a circle, centre O.
AEB is a tangent to the circle at E.

$CD = DE$
Angle $AEC = x°$

Find the size of angle OED, in terms of x.
Give reasons for each stage of your working.

(Total for Question 18 is 5 marks)