GCSE Mathematics (Linear) 1380

Formulae: Higher Tier

You must not write on this formulae page.
Anything you write on this formulae page will gain NO credit.

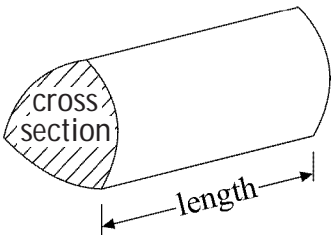

Volume of a prism = area of cross section × length

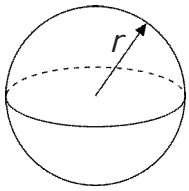

Volume of sphere $= \frac{4}{3}\pi r^3$

Surface area of sphere $= 4\pi r^2$

Volume of cone $= \frac{1}{3}\pi r^2 h$

Curved surface area of cone $= \pi r l$

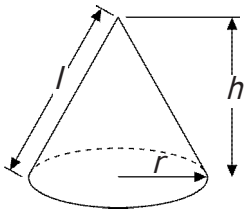

In any triangle ABC

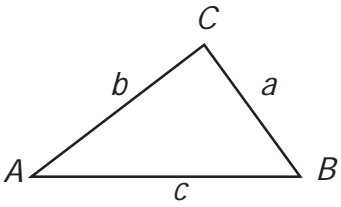

Sine Rule $\frac{a}{\sin A} = \frac{b}{\sin B} = \frac{c}{\sin C}$

Cosine Rule $a^2 = b^2 + c^2 - 2bc\cos A$

Area of triangle $= \frac{1}{2}ab\sin C$

The Quadratic Equation

The solutions of $ax^2 + bx + c = 0$ where $a \neq 0$, are given by

$$x = \frac{-b \pm \sqrt{(b^2 - 4ac)}}{2a}$$

Leave blank

Write your answers in the spaces provided.

You must write down all stages in your working.

1. Here is a list of ingredients for making a trifle for 4 people.

Trifle for 4 people	
120 g	of raspberry jelly
8	sponge fingers
420 m/	of custard
180 g	of tinned fruit

Rob is going to make a trifle for 6 people.
Work out the amount of each ingredient he needs.

..... g of raspberry jelly

..... sponge fingers

..... m/ of custard

..... g of tinned fruit

(Total 3 marks)

Q1

Leave blank

2.

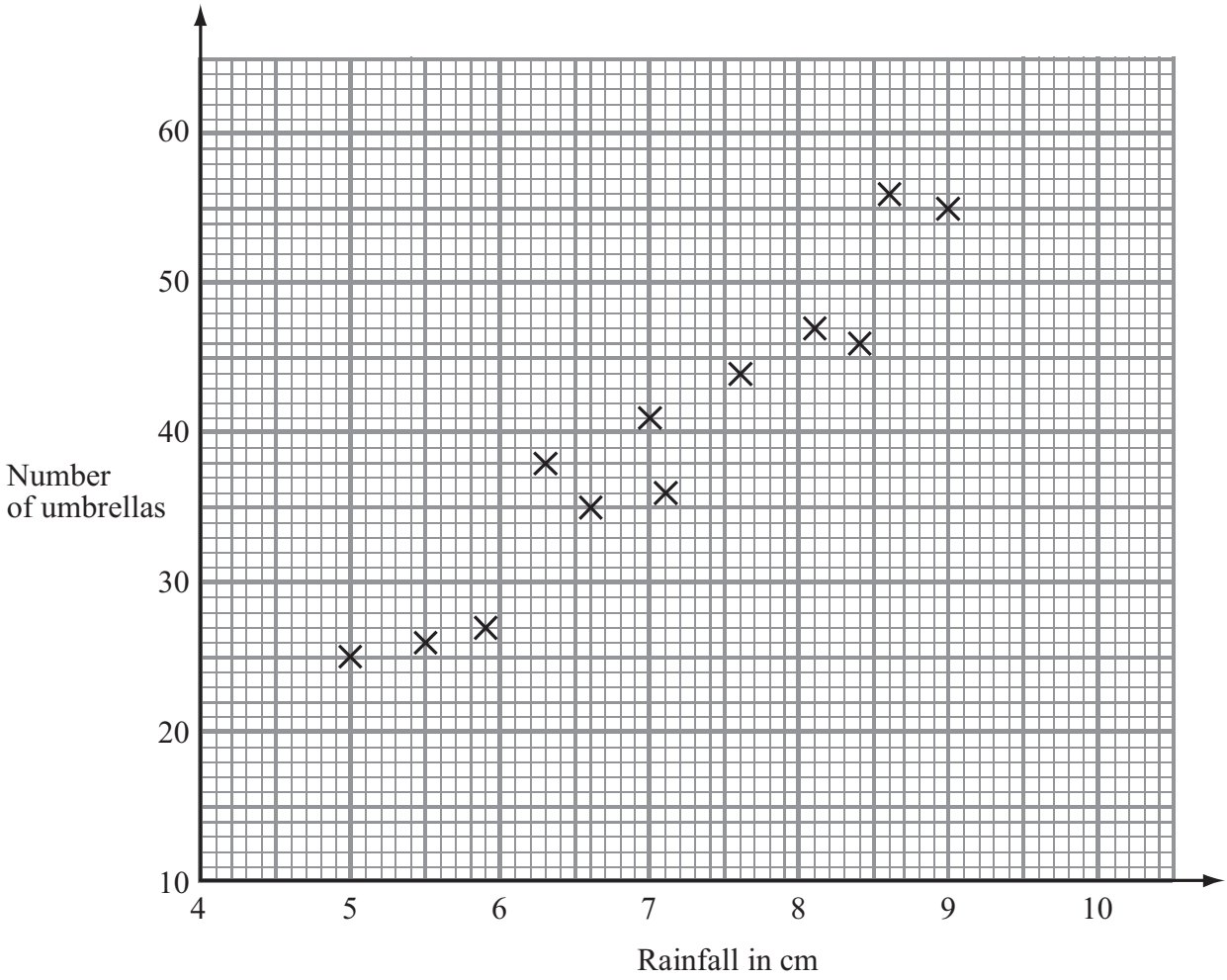

Mr Wither sells umbrellas.

The scatter graph shows some information about the number of umbrellas he sold and the rainfall, in cm, each month last year.

In January of this year, the rainfall was 6.1 cm.
During January, Mr Wither sold 32 umbrellas.

(a) Show this information on the scatter graph.

(1)

(b) What type of correlation does this scatter graph show?

.....

(1)

In February of this year, Mr Wither sold 40 umbrellas.

(c) Estimate the rainfall for February.

..... cm

(2)

(Total 4 marks)

Q2

N36762A0424

Leave blank

3. In August 2008, Eddie hired a car in Italy.

The cost of hiring the car was £620
The exchange rate was £1 = €1.25

(a) Work out the cost of hiring the car in euros (€).

€ .....
(2)

Eddie bought some perfume in Italy.

The cost of the perfume in Italy was €50
The cost of the same perfume in London was £42

The exchange rate was still £1 = €1.25

(b) Work out the difference between the cost of the perfume in Italy and the cost of the perfume in London.
Give your answer in pounds (£).

£ .....
(3)

Q3

(Total 5 marks)

N36762A0524

Turn over

Leave blank

4. (a) Complete the table of values for $y = 3x + 4$

x	–2	–1	0	1	2
y		1			10

(2)

(b)

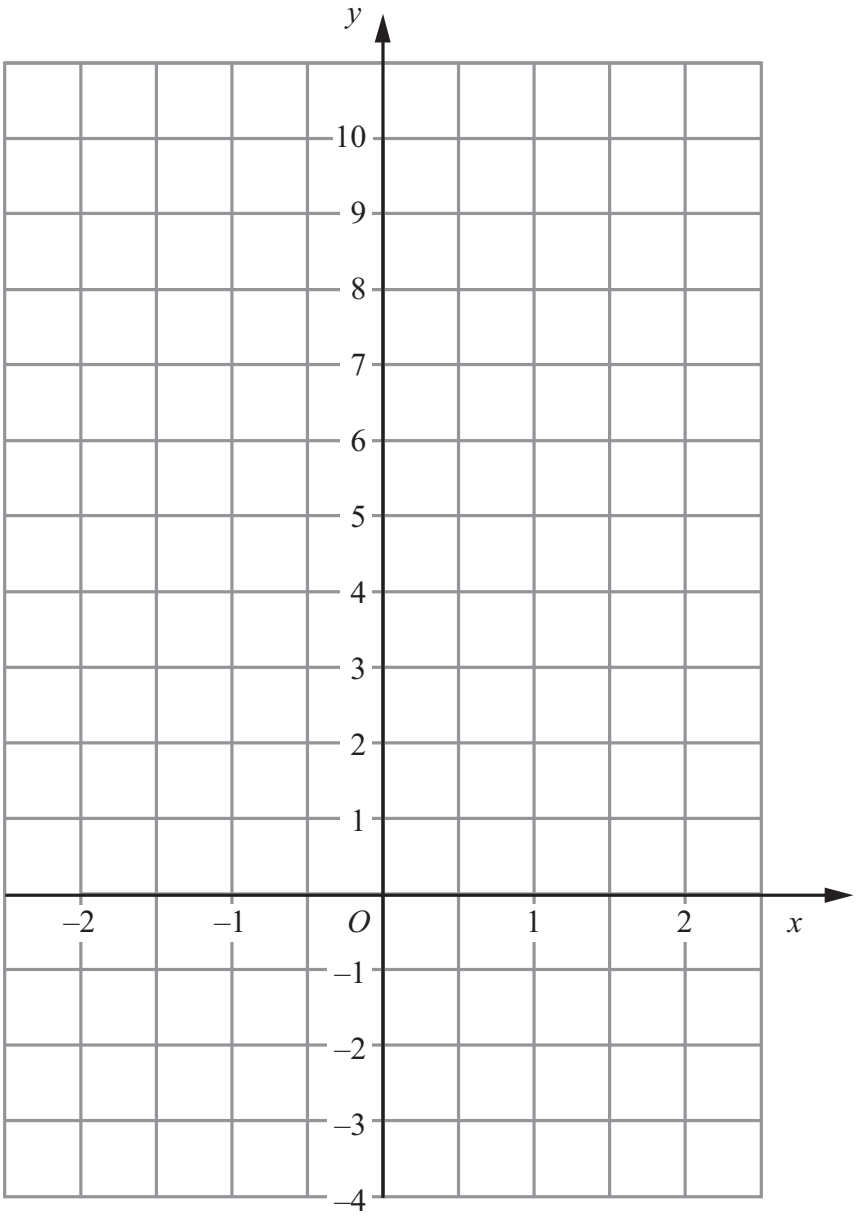

On the grid, draw the graph of $y = 3x + 4$

(2)

(Total 4 marks)

Q4

N36762A0624

Leave blank

5.

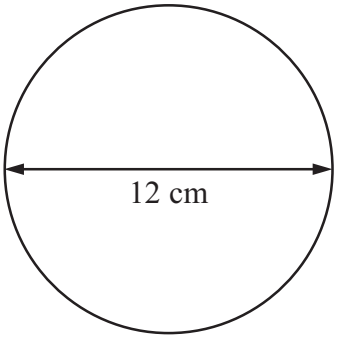

Diagram **NOT** accurately drawn

A circle has a diameter of 12 cm.

Work out the circumference of the circle.
Give your answer correct to 3 significant figures.

..... cm

(Total 2 marks)

Q7

6. The equation

$$x^3 + 10x = 25$$

has a solution between 1 and 2

Use a trial and improvement method to find this solution.
Give your answer correct to one decimal place.
You must show **all** your working.

x = ...

(Total 4 marks)

Q8

Leave blank

7. Work out £84 as a percentage of £350

..... %

(Total 2 marks)

Q9

8. There are some ribbons in a box.
The ribbons are green or red or yellow or white.

The table shows each of the probabilities that a ribbon chosen at random will be green or red or white.

Colour	**Green**	**Red**	**Yellow**	**White**
Probability	0.15	0.30		0.35

(a) Work out the probability that a ribbon chosen at random will be yellow.

.....
(2)

There are 500 ribbons in the box.

(b) Work out the number of red ribbons.

.....
(2)

(Total 4 marks)

Q10

Leave blank

9.

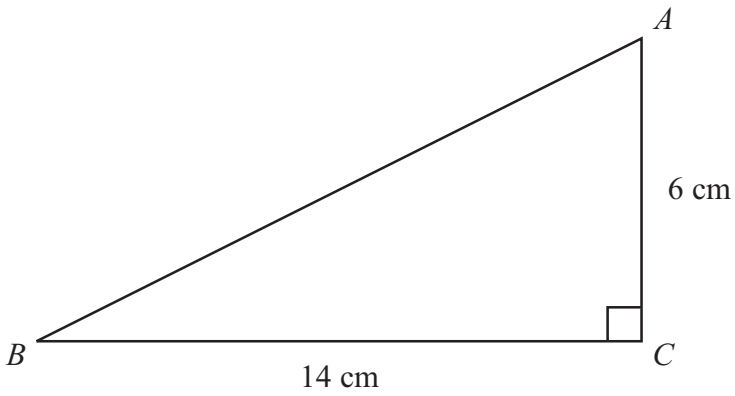

Diagram **NOT** accurately drawn

ABC is a right-angled triangle.
AC = 6 cm.
BC = 14 cm.

(a) Work out the area of triangle *ABC*.

..... cm^2
(2)

(b) Calculate the length of *AB*.
Give your answer correct to 2 decimal places.

..... cm
(3)

(Total 5 marks)

Q12

N36762A01124

Turn over

Leave blank

10. The table gives information about the number of CDs sold in a shop during each of the last 30 weeks.

Number of CDs (n)	Frequency		
$0 < n \leqslant 40$	3		
$40 < n \leqslant 80$	5		
$80 < n \leqslant 120$	12		
$120 < n \leqslant 160$	7		
$160 < n \leqslant 200$	3		

Calculate an estimate for the mean number of CDs sold each week.
Give your answer correct to 1 decimal place.

.....

(Total 4 marks)

Q14

11. $-4 < n \leqslant 1$
n is an integer.

(a) Write down all the possible values of n.

.....

(2)

(b) Solve $3x - 2 > x + 7$

.....

(2)

(Total 4 marks)

Q15

Leave blank

12.

(a) Factorise $x^2 - 7x + 10$

.....

(2)

(b) Solve $x^2 - 7x + 10 = 0$

$x =$ .....

or $x =$ .....

(1)

Q19

(Total 3 marks)

13.

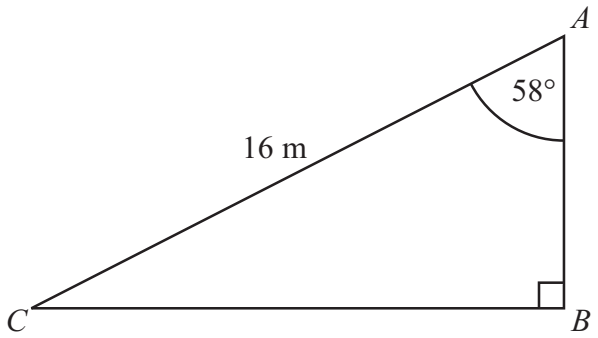

Diagram **NOT** accurately drawn

ABC is a right-angled triangle.
AC = 16 m.
Angle *CAB* = 58°

Calculate the length of *AB*.
Give your answer correct to 3 significant figures.

..... m

Q20

(Total 3 marks)

N36762A01624

Leave blank

14.

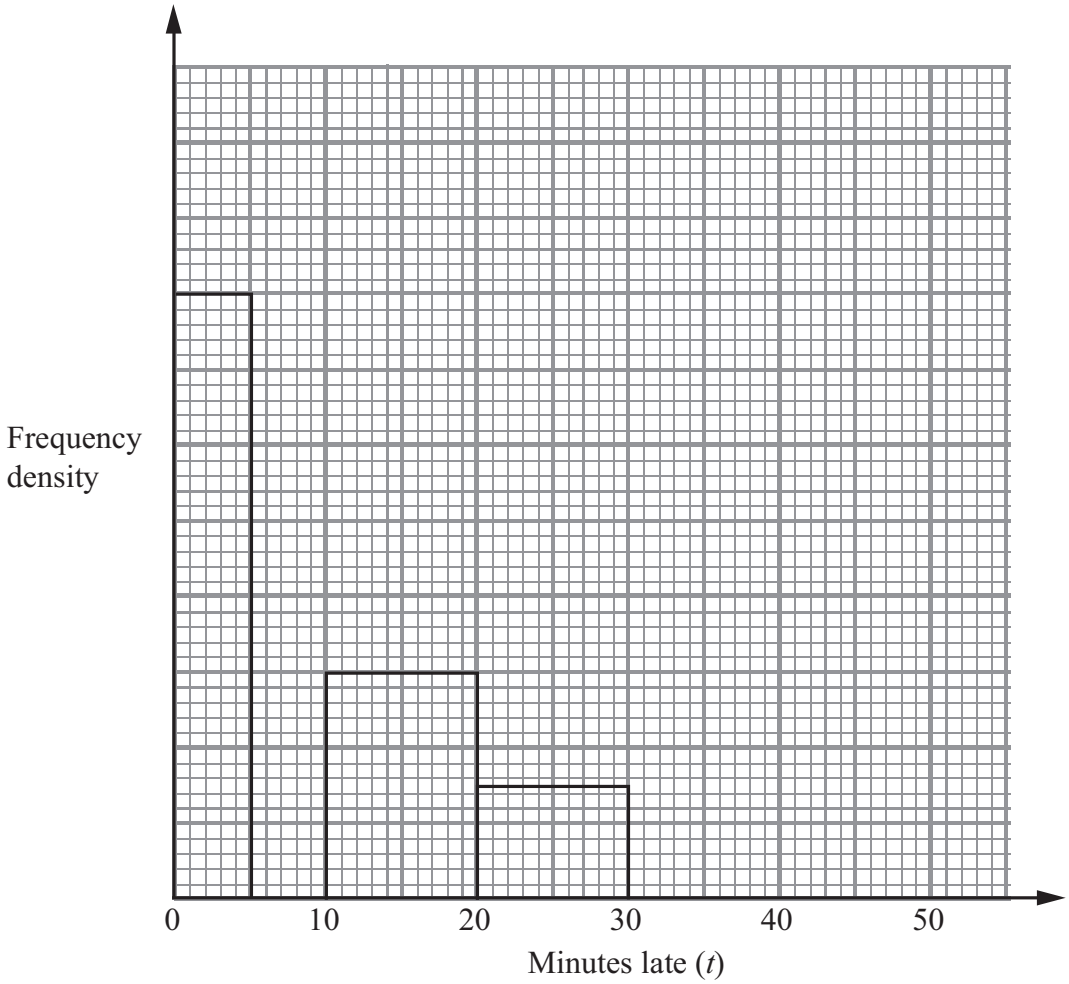

Some trains from Manchester to London were late.
The incomplete table and histogram gives some information about how late the trains were.

Minutes late (t)	**Frequency**
$0 < t \leqslant 5$	16
$5 < t \leqslant 10$	10
$10 < t \leqslant 20$	
$20 < t \leqslant 30$	
$30 < t \leqslant 50$	8

(a) Use the information in the histogram to complete the table.

(2)

(b) Use the information in the table to complete the histogram.

(2)

(Total 4 marks)

Q25

N36762A02024

Leave blank

15.

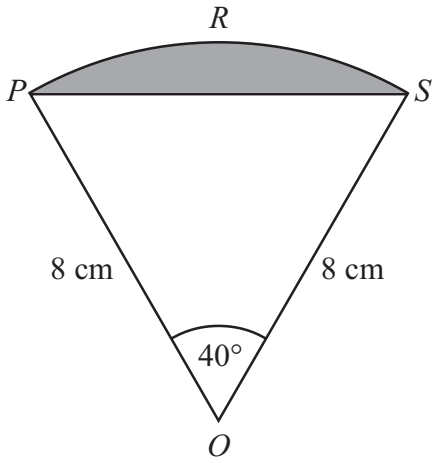

Diagram **NOT** accurately drawn

The diagram shows a sector of a circle with centre *O*.
The radius of the circle is 8 cm.

PRS is an arc of the circle.
PS is a chord of the circle.
Angle *POS* = 40°

Calculate the area of the shaded segment.
Give your answer correct to 3 significant figures.

..... cm^2 **Q26**

(Total 5 marks)

N36762A02124

Turn over