Higher (Grade 4-6) GCSE Mini Test 4

1 A car travels at an average speed of 65 miles per hour for 2 hours and 20 minutes.

Work out distance travelled by the car.
Give your answer to 1 decimal place.

151.7 miles

2 A piece of silver has a mass of 985 grams and a volume of 94 cm^3.

Work out the density of the piece of silver.

10.5 g/cm^3

3 Glen and Harper share some money in the ratio 2:3
Glen gets £G and Harper gets £H

India and Jade share the same amount of money as Glen and Harper.
They share their money in the ratio 3:1
India gets £I and Jade gets £J

Find $G:H:I:J$ **8 : 12 : 15 : 5**

4

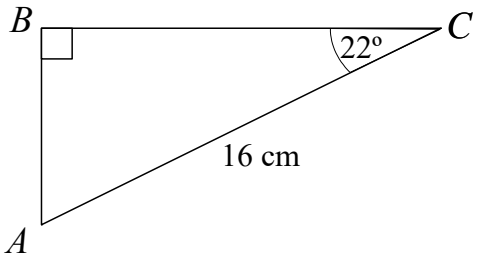

Calculate the length BC. **14.8 cm (1dp)**

5 Calculate $(5 \times 10^6) \times (3.5 \times 10^{-3})$
Give your answer in standard form.

1.75×10^4

6

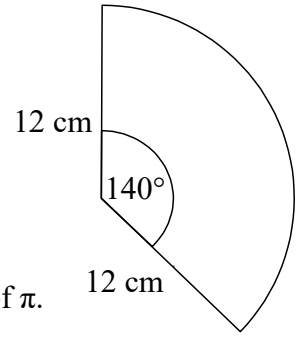

56π cm^2

Find the area of the sector.
Give your answer in terms of π.

7

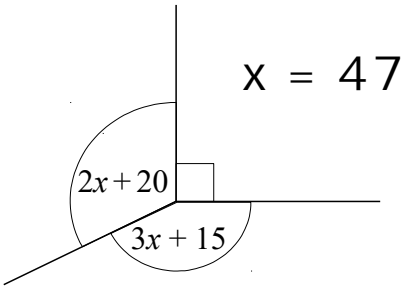

Work out the value of x.

$x = 47°$

8

Carly and James share some money in the ratio 5 : 3
Carly gets £32 more than James.

Work out how much money James gets.

£48

9 Simplify $(5ab^2)^3$

$125a^3b^6$

10 It takes 5 builders 4 days to build a wall.

Work out how many days it would take 2 builders to build the same wall.

10 days

11 Solve the simultaneous equations:

$$7x + 2y = 23$$
$$5x - 4y = 30$$

x = 4

y = -2.5

12

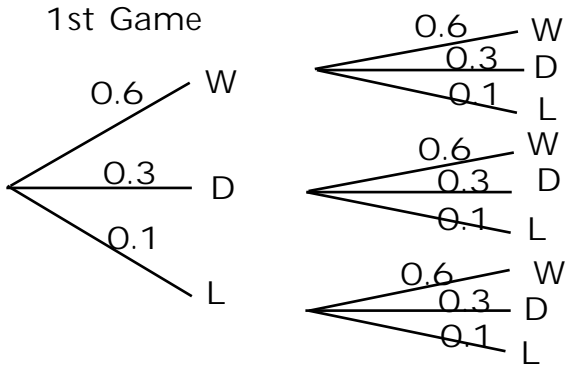

13 The size of each exterior angle in a regular polygon is 30°

Work out how many sides the polygon has.

12 sides

14 Find the lowest common multiple (LCM) of 28 and 40

280

15 Find an estimate for the mean temperature.

Temperature (°C)	Frequency
$14 < t \leqslant 18$	4
$18 < t \leqslant 22$	16
$22 < t \leqslant 26$	7
$26 < t \leqslant 30$	3

21.2°C

16 Mr Idris has 4 pairs of trousers, 8 shirts and 3 ties.

Work out the total number of ways of choosing a pair of trousers, a shirt and a tie.

96

17 Find the value of $(27x^9)^{\frac{2}{3}}$

$9x^6$

18 A car's value is decreasing by x% each year.

The car will half in value in 6 years, work out the value of x.
Give your answer to 1 decimal place.

10.9%

19

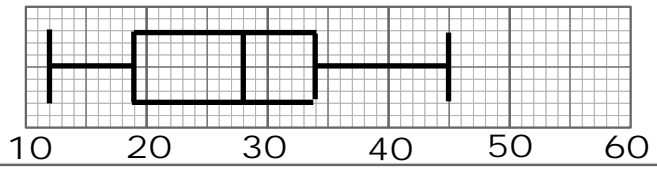

Lowest = 12
Inter Quartile Range = 15
Median = 28
Upper Quartile = 34
Highest = 45

Draw a box plot for this information.

20

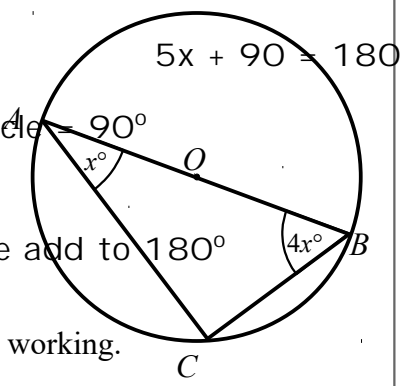

ACB = 90°

Angle in a semi circle = 90°

x = 18°

Angles in a triangle add to 180°

5x + 90 = 180

Find the value of x.
You must show all your working.