1

8, 12, 11, 5

Find the mean for the above numbers.

1 mark

2

1, 3, 10, 6, 5

Find the mean for the above numbers.

1 mark

3

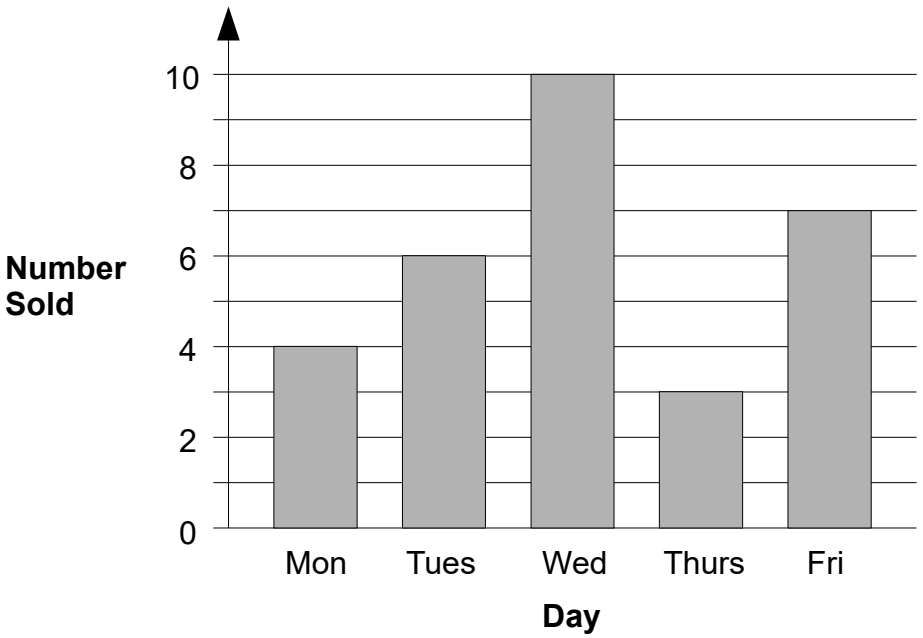

The bar chart shows the number of cars sold by a car dealer during the week.

What is the mean number of cars sold each day?

Show Your method

cars

2 marks

4

4, 8, 5, 2

Find the mean for the above numbers.

1 mark

5

1.1, 1.2, 1.2, 1.4, 1.6, 1.9

Find the mean for the above numbers.

1 mark

6

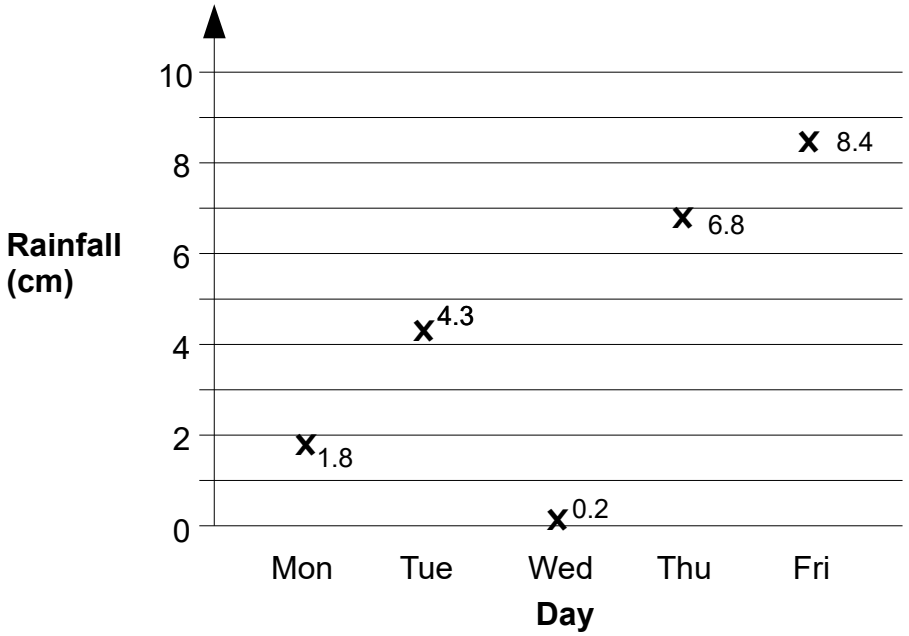

This graph shows the amount of rainfall in cm for 5 days.

What was the **mean** amount of rainfall, to one decimal place?

Show Your method

cm

2 marks