1

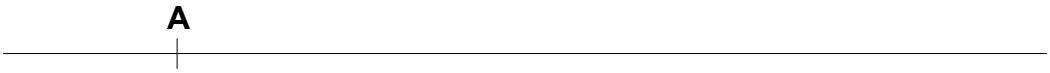

On the line below, mark the point that is 5.3 centimetres from A.

1 mark

2

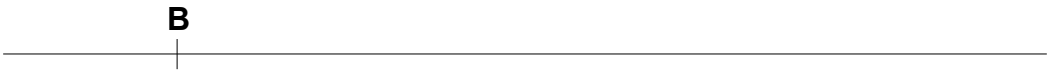

On the line below, mark the point that is 110 millimetres from B.

1 mark

3

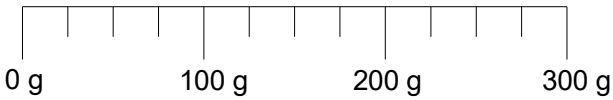

Draw an arrow pointing to 175 g on the scale below.

1 mark

4

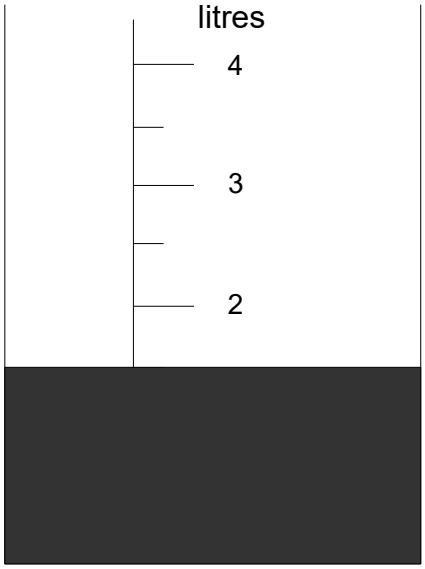

Some dark liquid is poured into a measuring jug as shown

In litres, how much liquid is in the jug?

litres

1 mark

5

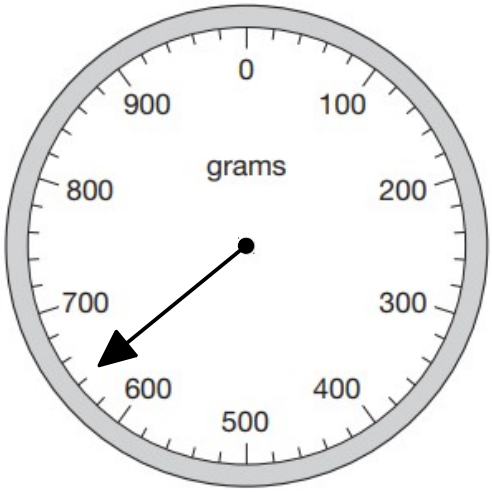

Some apples are placed on a weighing scale. The pointer shows the mass of the apples.

In grams, what is the mass of the apples?

grams

1 mark

6

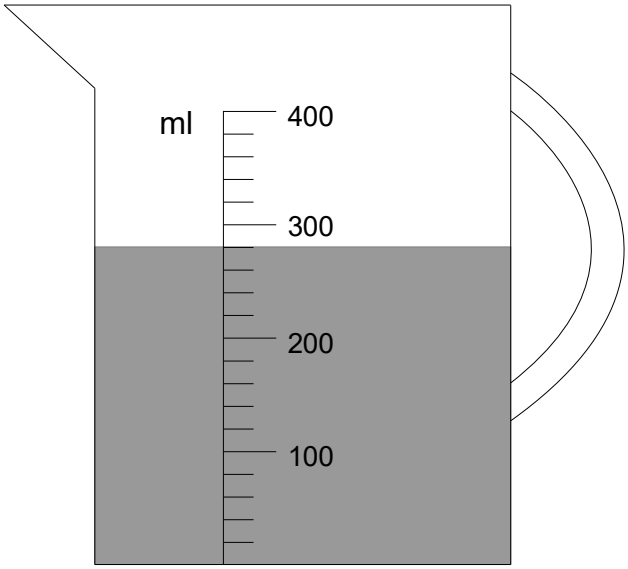

Some liquid is poured into a measuring jug as shown

How much liquid is in the jug?

ml

1 mark