1

$\frac{16}{19}$ $\frac{9}{19}$ $\frac{13}{19}$

Write these fractions in order, starting with the **smallest**.

☐ ☐ ☐

smallest

1 mark

2

$\frac{6}{11}$ $\frac{9}{11}$ $\frac{2}{11}$ $\frac{5}{11}$

Write these fractions in order, starting with the **smallest**.

☐ ☐ ☐ ☐

smallest

1 mark

3

$\frac{2}{5}$ $\frac{3}{10}$ $\frac{7}{20}$

Write these fractions in order, starting with the **smallest**.

☐ ☐ ☐

smallest

1 mark

4

$\frac{9}{24}$ $\frac{1}{3}$ $\frac{1}{4}$ $\frac{5}{12}$

Write these fractions in order, starting with the **smallest**.

☐ ☐ ☐ ☐

smallest

1 mark

5

Tick the fractions numbers that are more **than** $\frac{2}{5}$

$\frac{1}{2}$ ☐

$\frac{3}{10}$ ☐

$\frac{22}{50}$ ☐

$\frac{9}{25}$ ☐

$\frac{4}{10}$ ☐

2 marks

6

$1\frac{3}{5}$ $\frac{7}{4}$ $1\frac{7}{10}$

Write these fractions in order, starting with the **smallest**.

☐ ☐ ☐

smallest

1 mark