**1** A team of people win £90 in a quiz

They share the money equally.

They get £15 each.

How many people were on the quiz team?

1 mark

**2** Here are three number cards.

5 4 7

Billy makes a 2-digit number and a 1-digit number.

He multiplies the numbers together.

The answer is an **odd number**

What could Billy's multiplication be?

× 

1 mark

**3** Rory buys 3 large packs of stickers and 2 small packs of stickers.

Each large packs contains 24 stickers. Each small pack contains 8 stickers.

How many **stickers** did Rory buy all together?

Show Your method

stickers

2 marks

**4** There is 1500ml of juice in a jug.

Ali and Bailey pour 350ml each.

Casey and Drew share the rest of the juice equally.

How much juice does Drew get?

Show Your method

ml

2 marks

**5** Alan is making bunches of flowers.

Each bunch must contain 14 flowers.

Alan has 540 flowers.

How many **complete** bunches of flowers can Alan make?

Show Your method

bunches

2 marks

**6** Ava is buying three cups of tea.

She pays with a £20 note.

Her change is £14.45

What is the cost of **one** cup of tea?

Show Your method

£

2 marks

**7** Evan has 560 cm of string.

Evan wants to cut as many 18cm pieces of string as possible.

How many 18cm pieces of string can Evan cut?

1 mark

How much string will be left over?

cm

1 mark

**8** In a football league a team gets 3 points for a win, 1 point for a draw and 0 points for a loss.

After the first 30 games a team has 58 points.

There are 38 games in the season.

What is the greatest number of points the team can get in the season?

Show Your method

points

2 marks

**9** A theatre group is selling tickets to a performance.

Each adult ticket costs £14.
93 adult tickets are sold.

Each child ticket costs £7.
32 child tickets are sold.

How much money do he group get from ticket sales **altogether**?

Show Your method

£

2 marks