1 $2 \times 54 =$

1 mark

2 $584 \div 8 =$

1 mark

3 $9 \times 31 =$

1 mark

4 193 × 4

1 mark

5 6 × 42 =

1 mark

6 609 ÷ 7 =

1 mark

7

$$\begin{array}{r} 2874 \\ \times\ 31 \\ \hline \end{array}$$

Show your method

2 marks

8

$$\begin{array}{r} 517 \\ \times\ 64 \\ \hline \end{array}$$

Show your method

2 marks

9

$$\begin{array}{r} 947 \\ \times\ 26 \\ \hline \end{array}$$

Show your method

2 marks

10

$19\overline{)7\,0\,3}$

Show your method

2 marks

11

$53\overline{)1\,2\,1\,9}$

Show your method

2 marks

12

$46\overline{)2\,7\,1\,4}$

Show your method

2 marks

13

$39\overline{)5546}$

Show your method

2 marks

14

$$\begin{array}{r} 2531 \\ \times\ \ 68 \\ \hline \end{array}$$

Show your method

2 marks

15

$$\begin{array}{r} 497 \\ \times\ \ 23 \\ \hline \end{array}$$

Show your method

2 marks

16

$34\overline{)9\,1\,8}$

Show your method

2 marks

17

$$\begin{array}{r} 2\,5\,6\,9 \\ \times\quad 4\,3 \\ \hline \end{array}$$

Show your method

2 marks

18

$89\overline{)8\,0\,9\,9}$

Show your method

2 marks

19 Erin wants to send 340 letters. She needs to put a stamp on each letter.

Erin can buy stamps in books of 6.

How many full books of stamps will Erin need?

full books

1 mark

How many more stamps will Erin need?

1 mark

20 Ellie chose a number.

She multiplied it by 9

Then she added 61

Her answer was 1,123

What number did Ellie choose?

Show Your method

2 marks

21 There are 12 doughnuts in a box.

A shop gets a delivery of 8 boxes of doughnuts each day.

How many doughnuts are delivered to the shop in **7 days**.

Show Your method

doughnuts

2 marks

22 Jules is making bunches of flowers.

Each bunch must contain 16 flowers.

Jules has 750 flowers.

How many **complete** bunches of flowers can Jules make?

Show Your method

bunches

2 marks